Valentine's Day Multiplication

CounttheValentine's Day items and multiply numbers.Write the answers in the box.

5 x 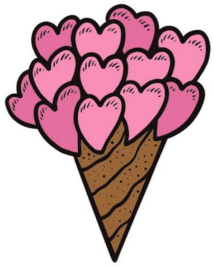	
3 x 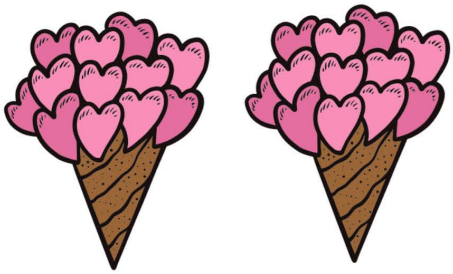	
2 x 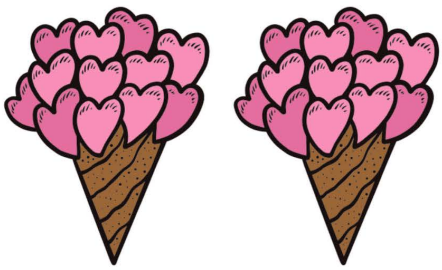	
4 x 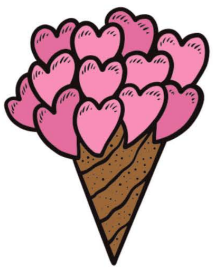	

www.marysprintables.com